Reading a Pie Graph

Name:

Use the graph to solve.

Favorite Pet

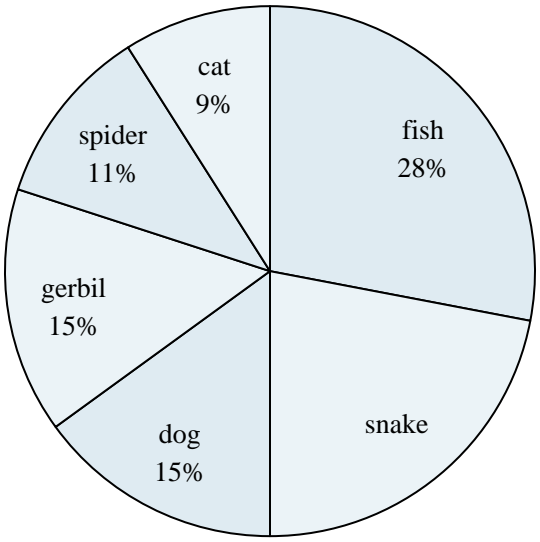

1) Which two pets did about half the people say was their favorite?

2) What percent of people preferred either the gerbil or the cat?

3) Which pet did the greatest number of people like?

4) Which pet did the least amount of people say was their favorite?

5) What percent of people said the dog was their favorite pet?

Class Election Results

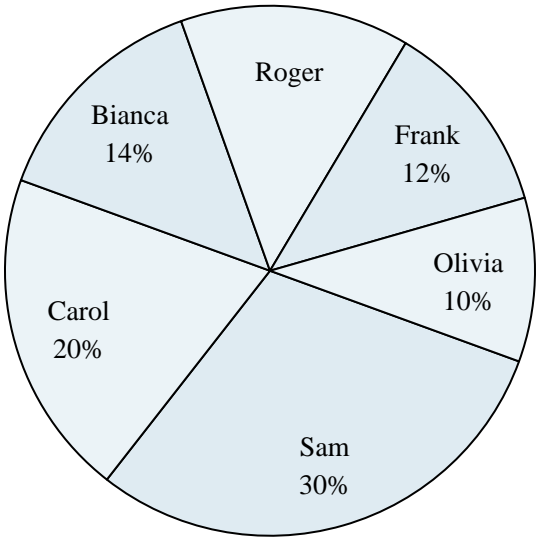

6) What percent of people voted for Frank?

7) Who won the election?

8) Which two candidates had about half the votes?

9) What percent of people voted for either Bianca or Olivia?

10) Who got the least number of votes?

Answers

1. _____
2. _____
3. _____
4. _____
5. _____
6. _____
7. _____
8. _____
9. _____
10. _____

1-10	90	80	70	60	50	40	30	20	10	0

Reading a Pie Graph

Name: **Answer Key**

Use the graph to solve.

Favorite Pet

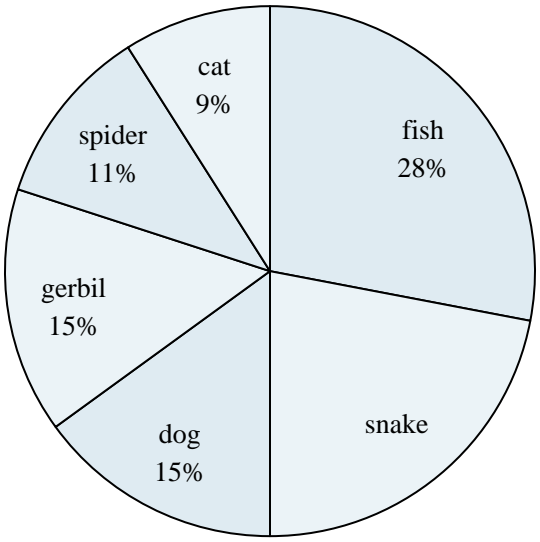

1) Which two pets did about half the people say was their favorite?

2) What percent of people preferred either the gerbil or the cat?

3) Which pet did the greatest number of people like?

4) Which pet did the least amount of people say was their favorite?

5) What percent of people said the dog was their favorite pet?

Class Election Results

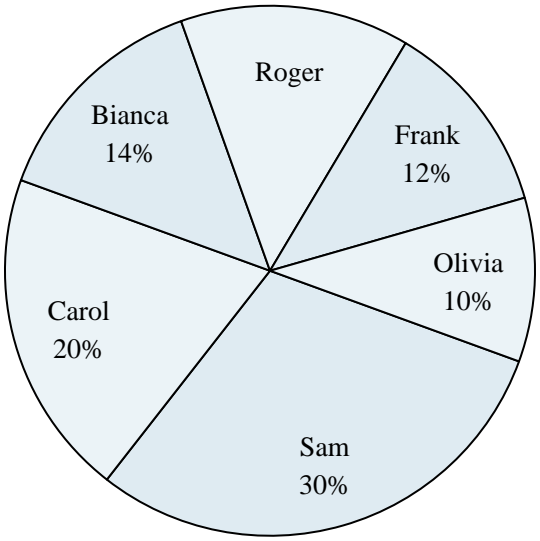

6) What percent of people voted for Frank?

7) Who won the election?

8) Which two candidates had about half the votes?

9) What percent of people voted for either Bianca or Olivia?

10) Who got the least number of votes?

Answers

1. fish & snake
2. 24%
3. fish
4. cat
5. 15%
6. 12%
7. Sam
8. Sam & Carol
9. 24%
10. Olivia

1-10	90	80	70	60	50	40	30	20	10	0